Spring

Maths Activity Booklet

Name: _____

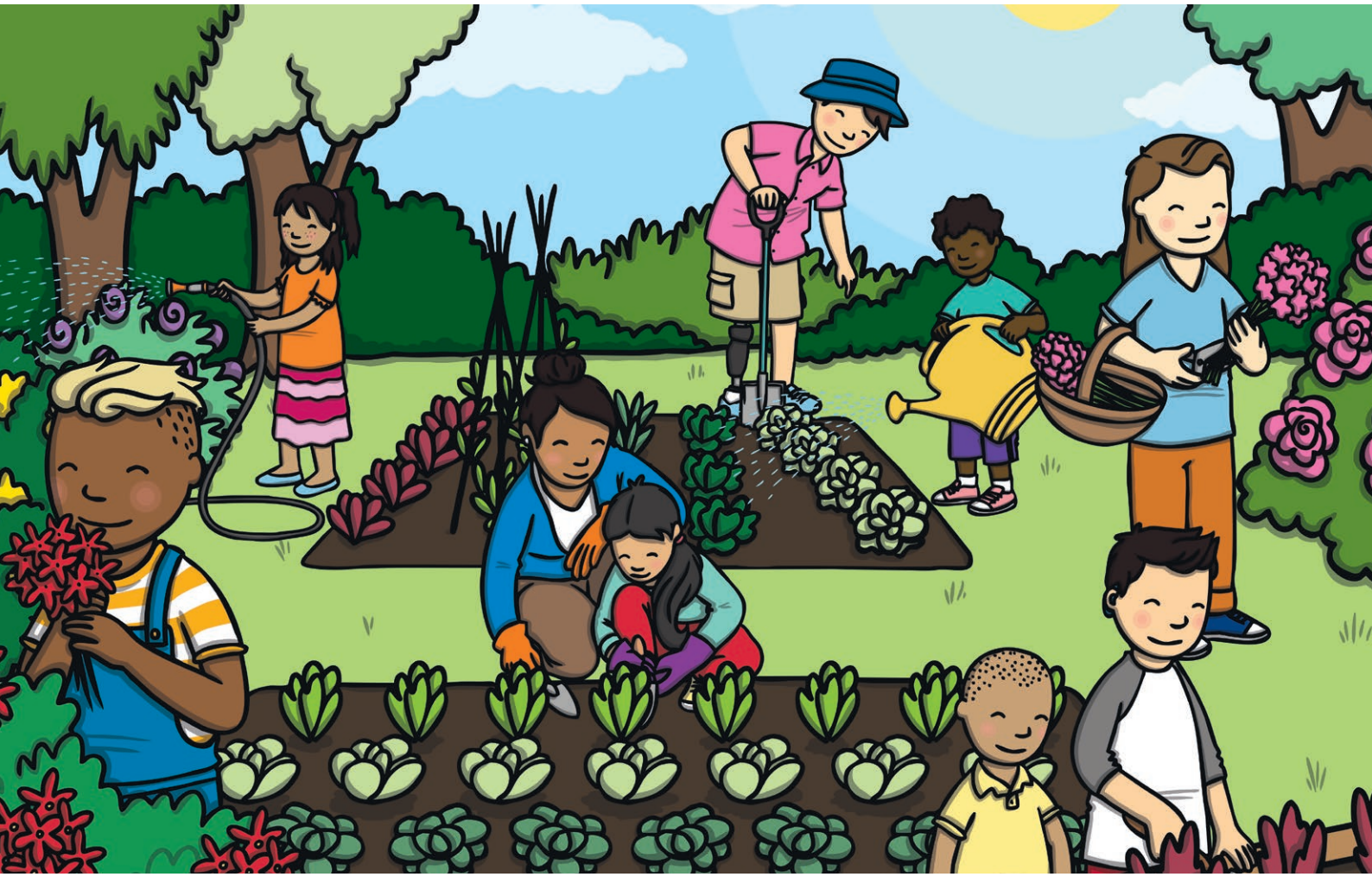

twinkl visit twinkl.com

Springtime Colour by Multiplication

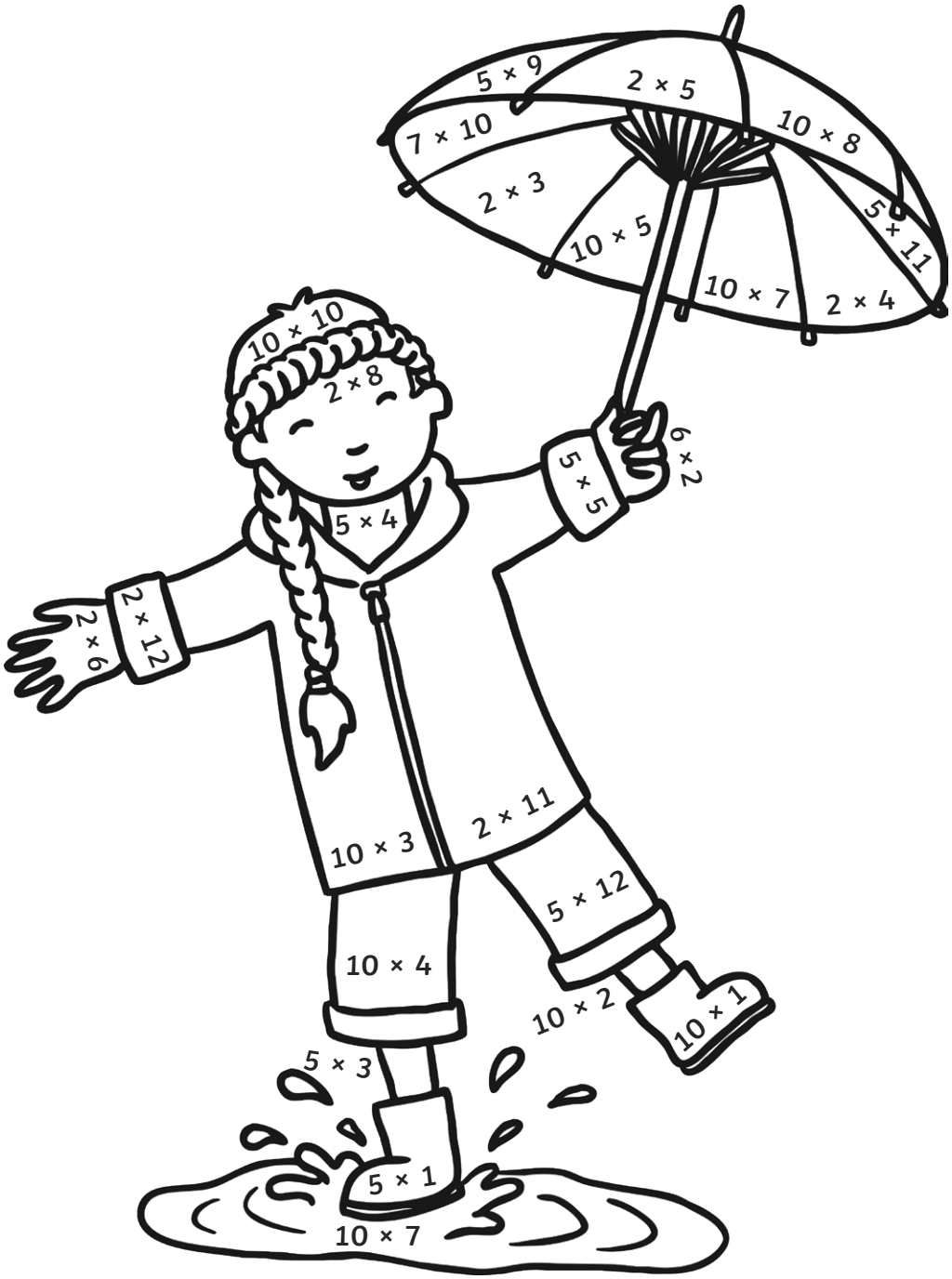

Answer:	1-10	11-20	21-30	31-60	61-80	81-100
Colour:	Red	Skin colour of your choice	Yellow	Green	Blue	Brown

visit twinkl.com

2D Shape Picture

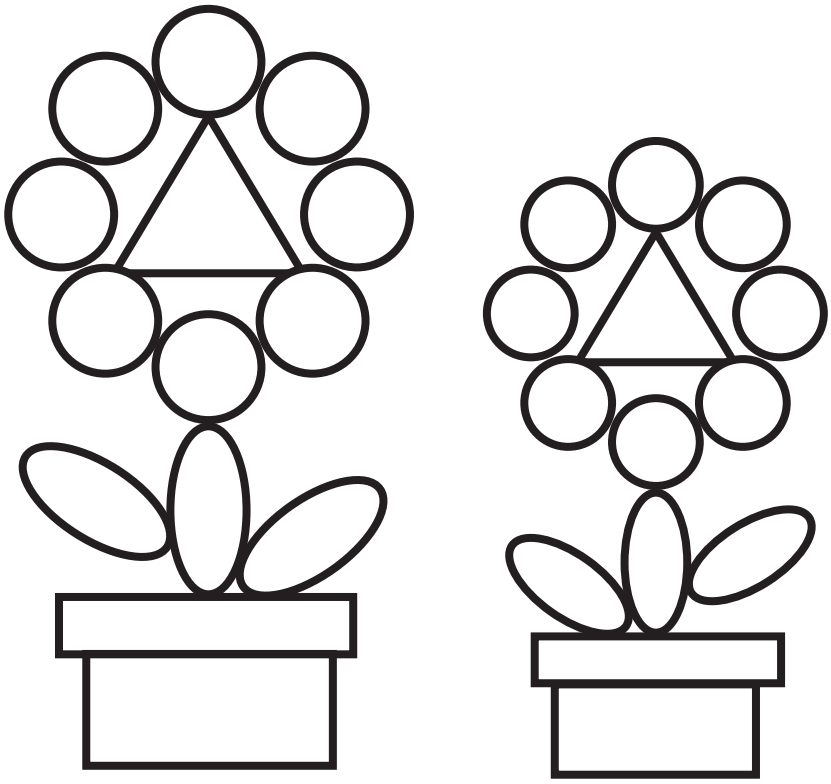

Write the shape properties and colour the 2D shapes hidden in this spring picture.

Shape	Name	Number of Sides	Number of Vertices	Colour
○				Pink
△				Yellow
▭				Brown
⬭				Green

visit twinkl.com

Spring Mosaic

Solve the calculations to reveal the hidden picture.
Each answer has a special colour.

Answer:	**1-12**	**14-35**	**40-55**	**60-80**
Colour:	Green	Yellow	Orange	Brown

				37 + 15				
		22 + 10	20 + 20	39 + 11	50 – 10	35 – 12		
	15 + 14	11 + 12	80 – 30	44 + 6	55 – 12	18 + 12	19 + 8	
		35 – 9	34 – 10	30 – 5	29 + 3	13 + 10		
				10 + 10				
	3 + 8			6 + 6			7 + 3	
		15 – 4		10 – 8		3 + 3		
			5 + 5	5 + 3	19 – 10			
30 + 30	90 – 20	55 + 25	70 – 9	11 – 1	55 + 11	56 + 15	35 + 35	80 – 12

visit twinkl.com

Comparing Numbers to 100

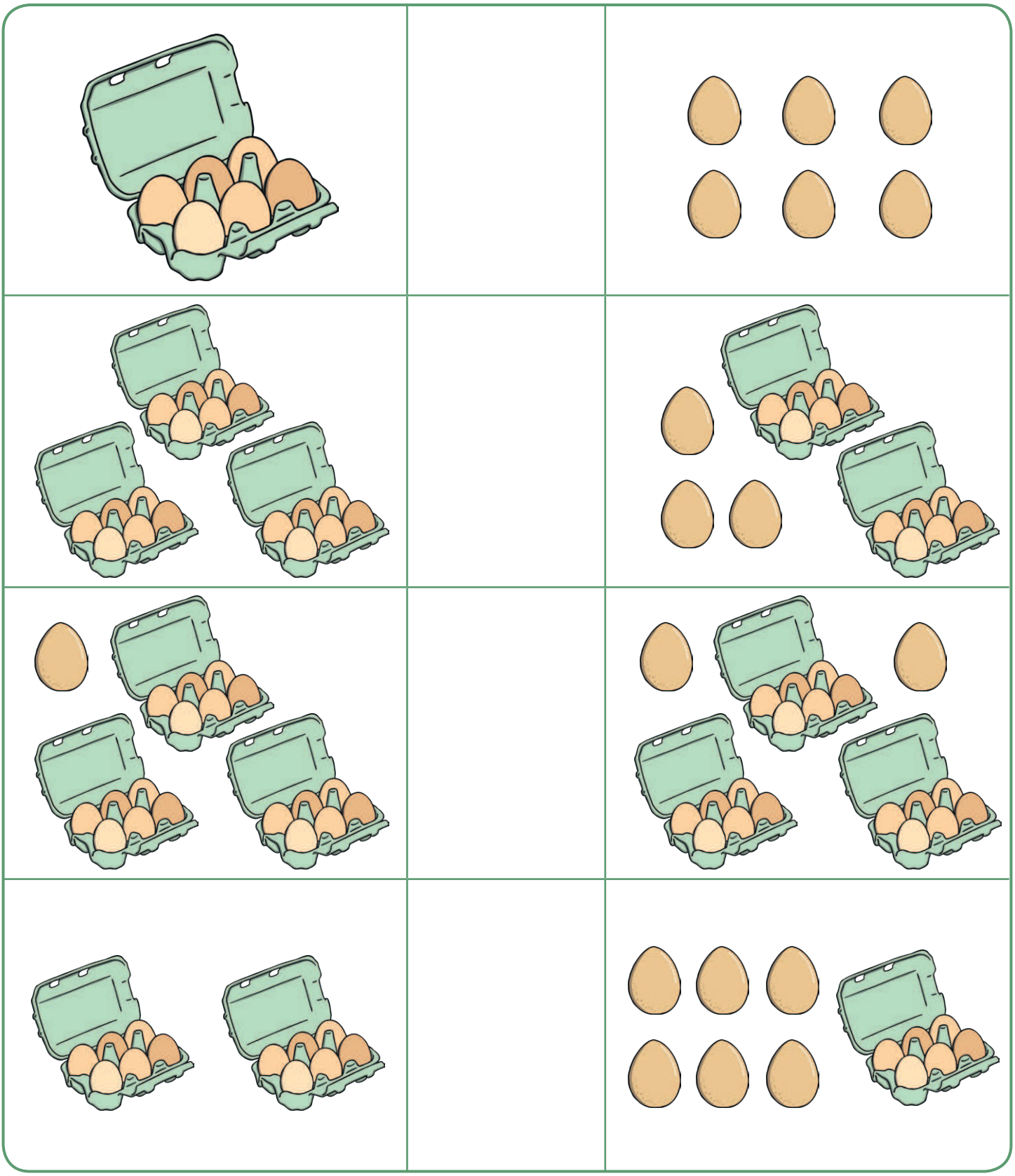

Use the >, < or = symbol to compare the number of eggs.

visit twinkl.com

Count in 3s Dot to Dot

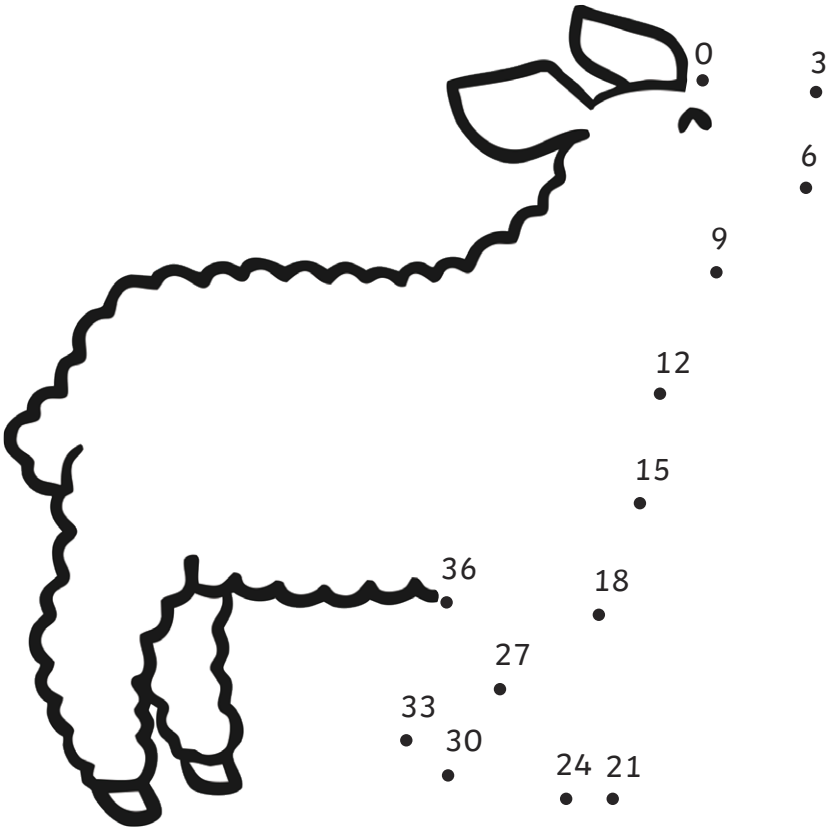

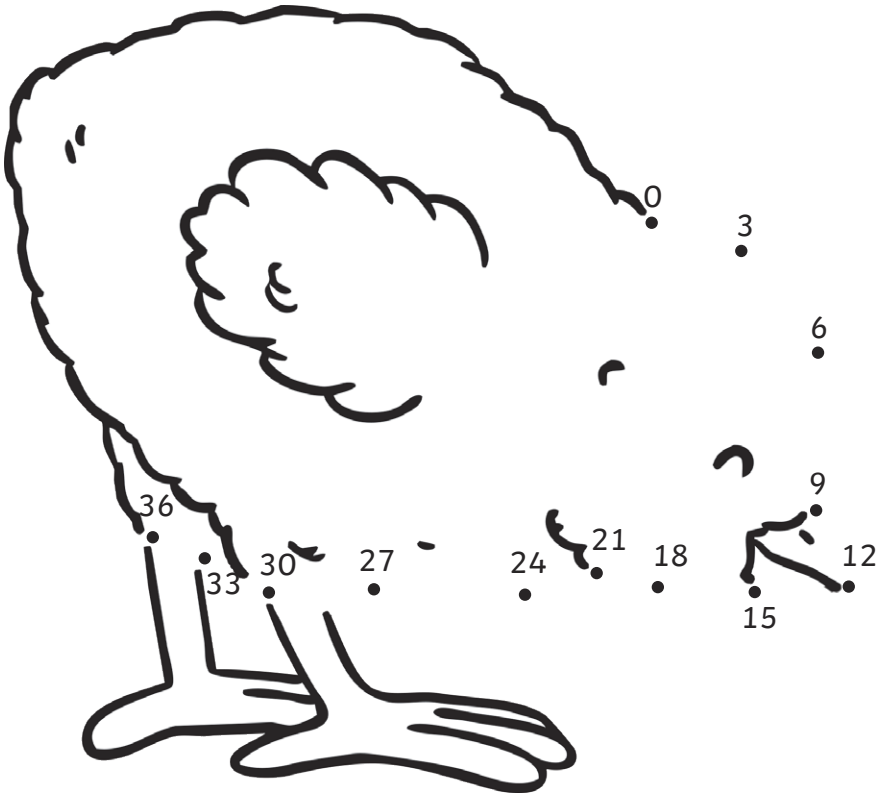

Join the dots to reveal the two spring pictures!

visit twinkl.com

Spring Lines of Symmetry

Complete the other halves of these spring pictures.

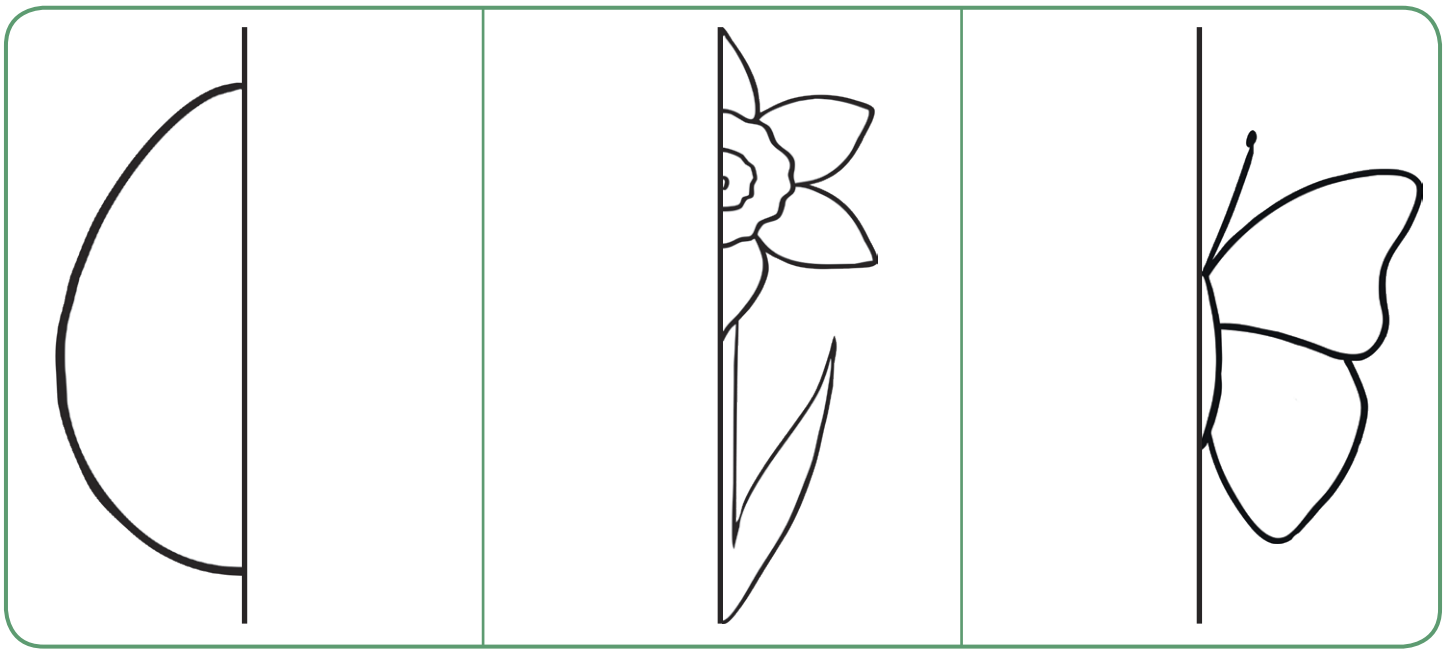

Are these lines of symmetry correct? Tick or cross.

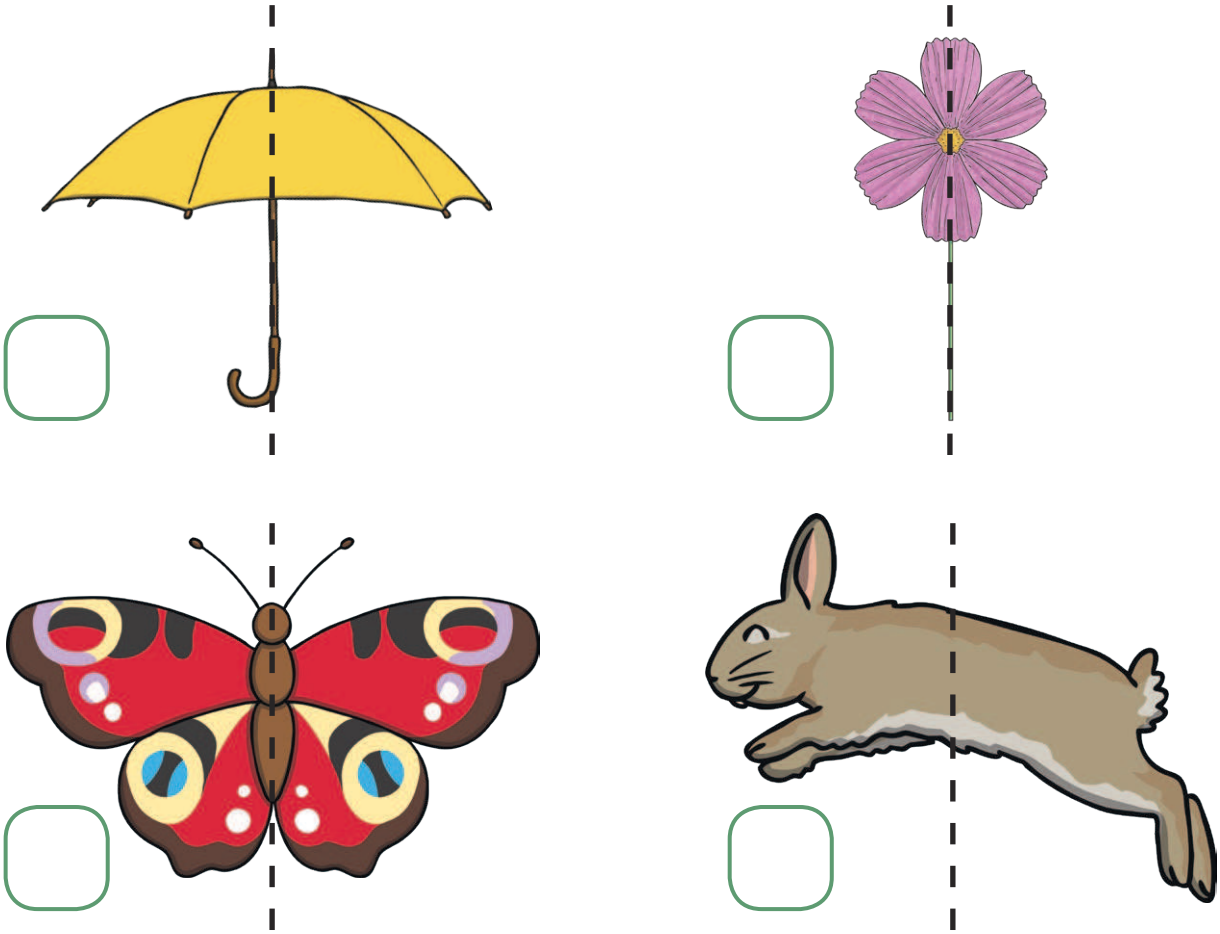

visit twinkl.com

Spring Fractions

Colour the correct fractions of the spring pictures.

For each group of spring pictures, colour in $\frac{1}{2}$.

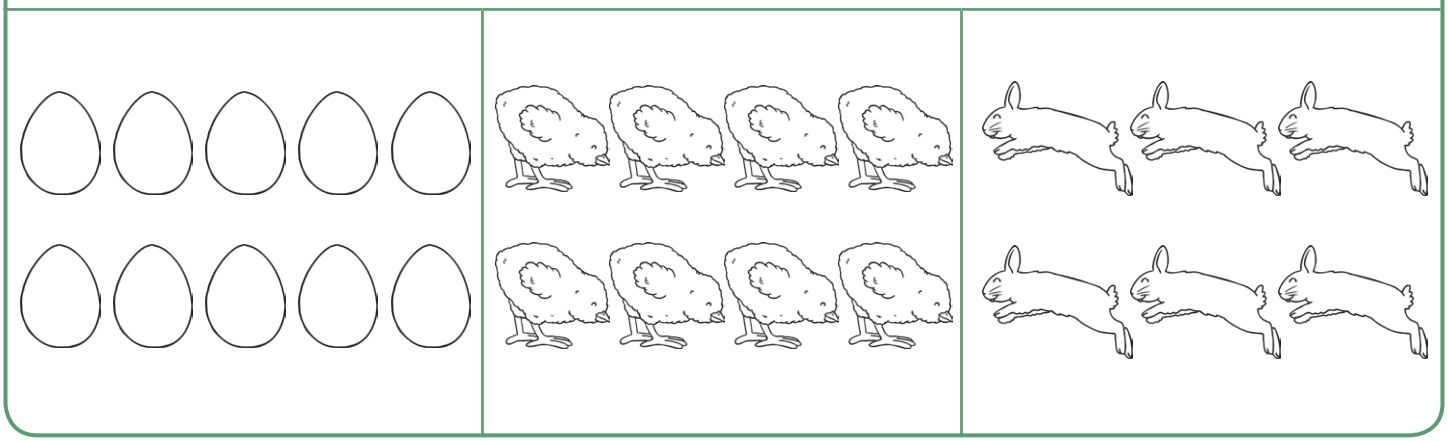

For each group of spring pictures, colour in $\frac{1}{4}$.

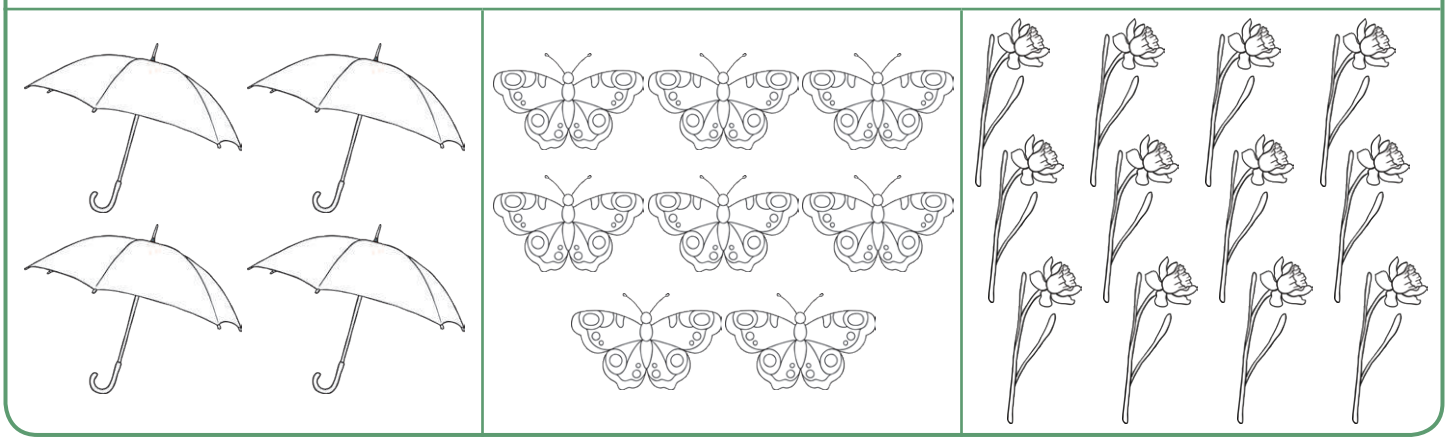

For each group of spring pictures, colour in $\frac{1}{3}$.

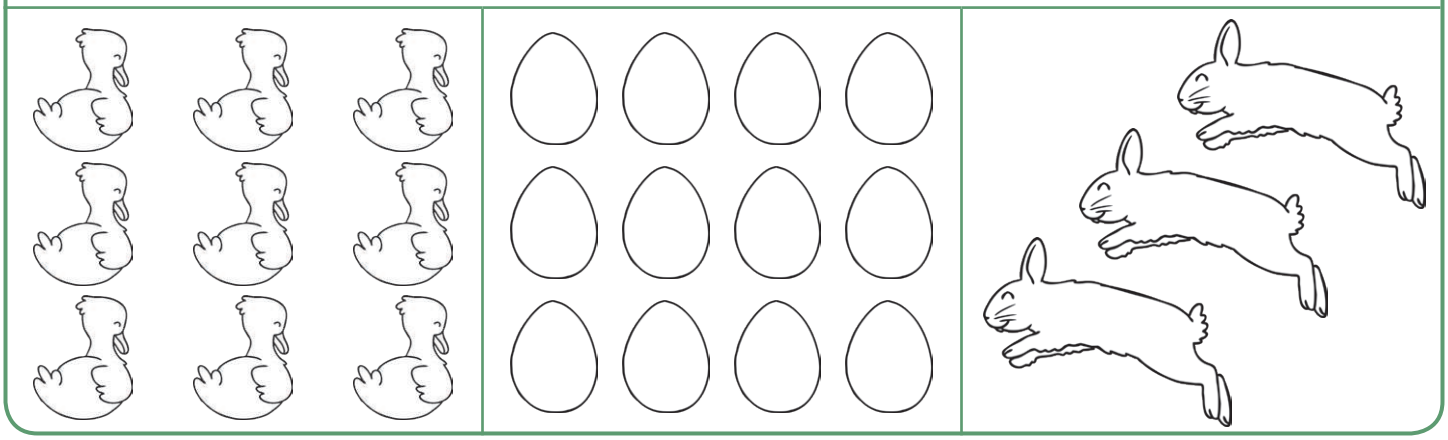

visit twinkl.com

Measuring Length and Height

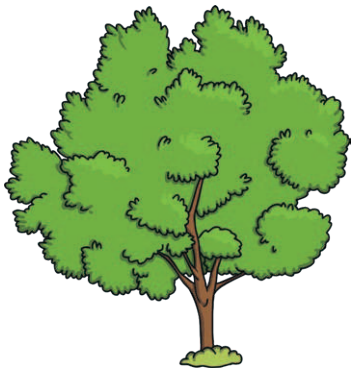

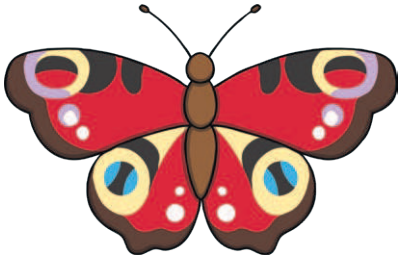

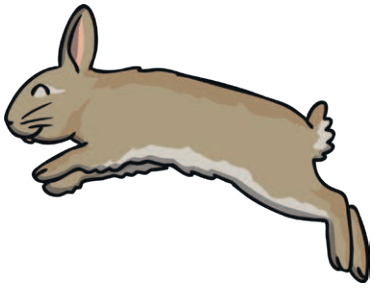

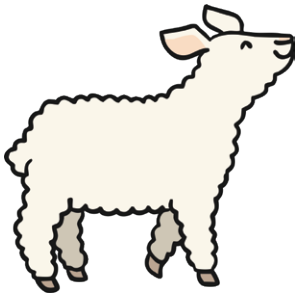

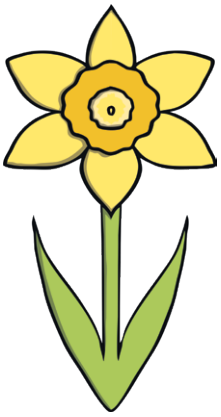

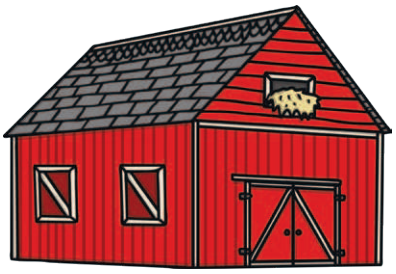

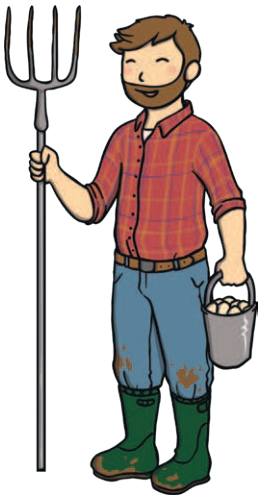

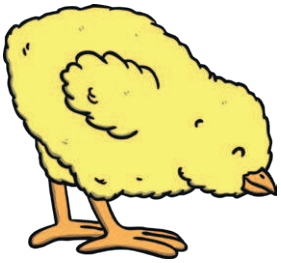

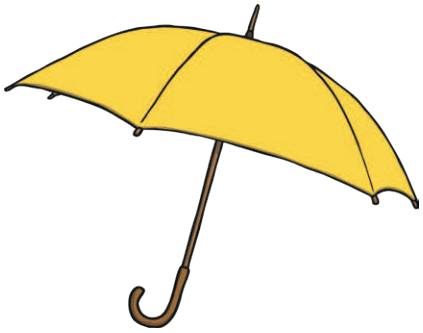

Circle the objects you would measure in centimetres. Tick the objects you would measure in metres.

visit twinkl.com

Odd and Even Farm Game

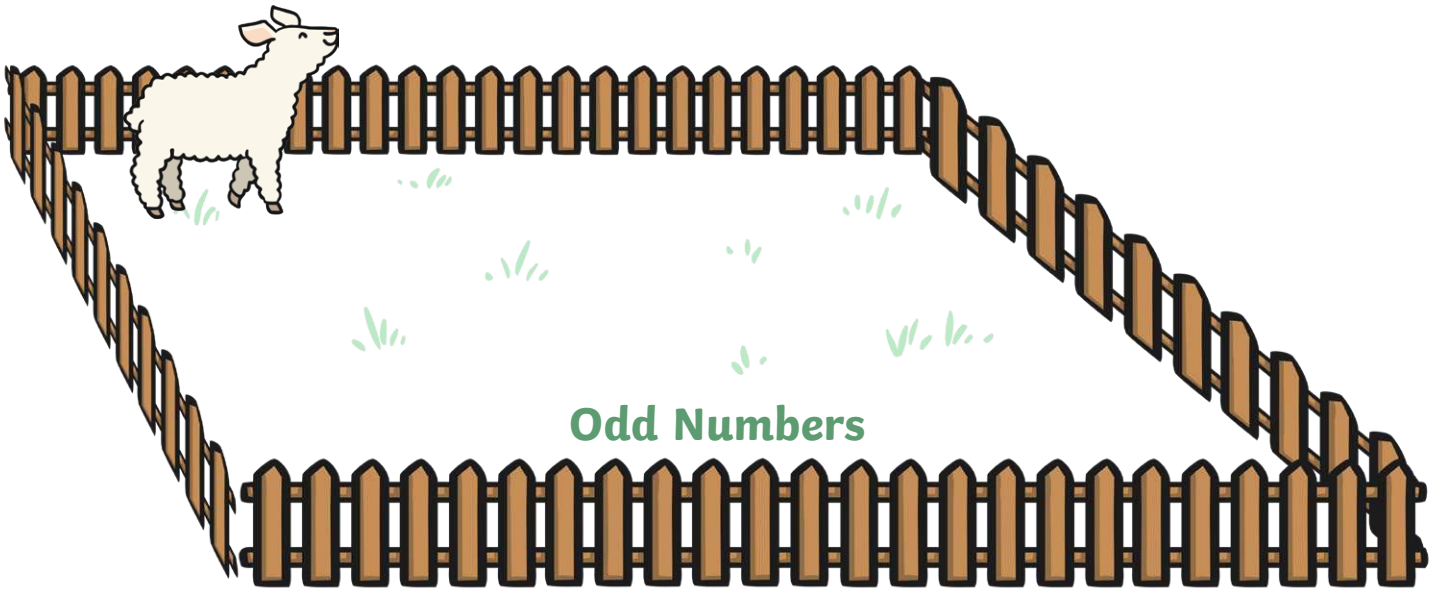

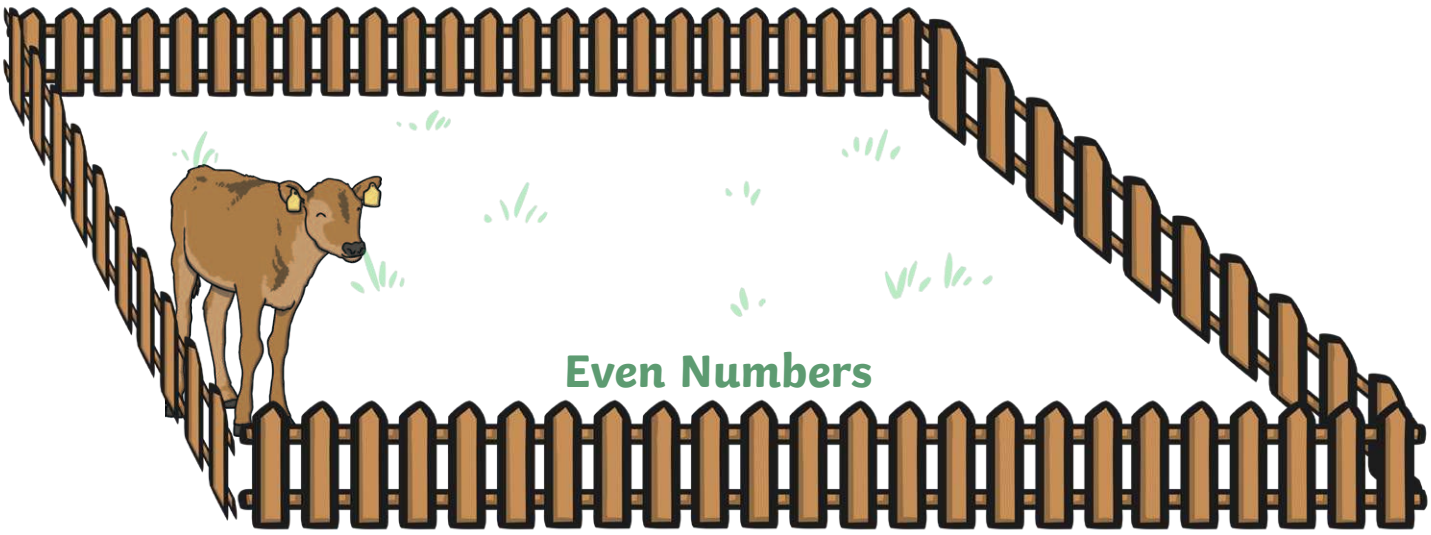

You will need:

- Two players
- Two 1-6 dice

Instructions

- Decide which player is collecting even numbers and which player is collecting odd numbers.
- When it's your turn, roll both dice and add the numbers together. If the answer is odd, write the number in the lamb's field. If it is even, write it in the calf's field. The first player to collect 10 numbers in their field is the winner.

visit twinkl.com

Spring Shopping

Work out how much change you would get if you bought these items.

You buy	You Pay	Change
£1.00 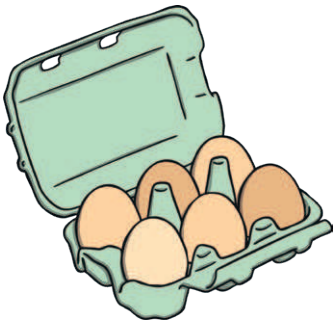	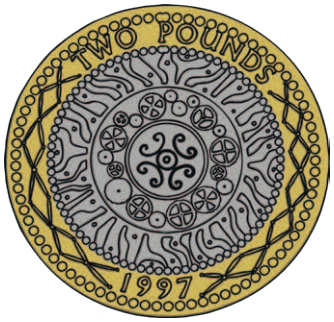	
80p 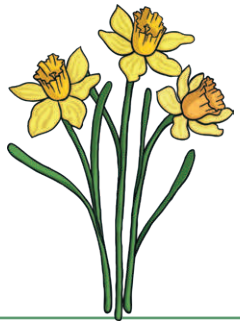	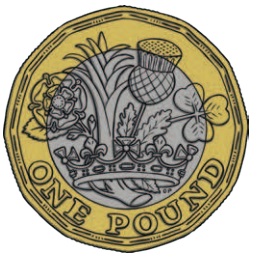	
20p 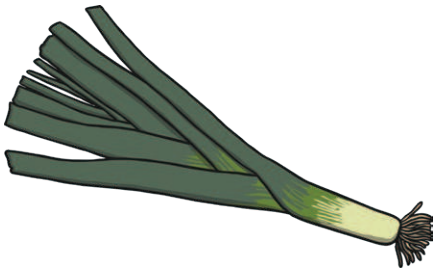	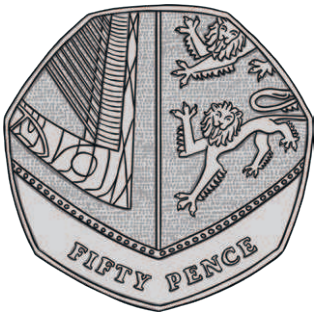	
60p 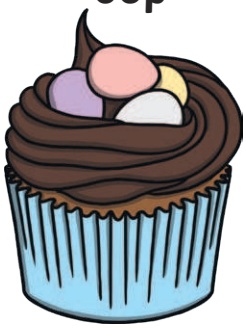	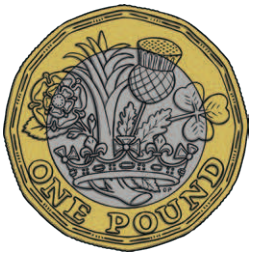	

Challenge: Which coins could you get for your change?

visit twinkl.com

Spring Division by Grouping

Use the spring pictures to complete the sentences and the calculations.

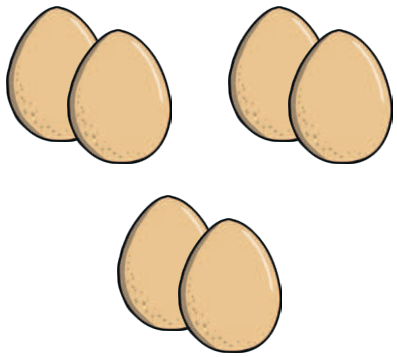	There are ◯ altogether. There are ◯ groups. There are ◯ in each group.	◯ ÷ ◯ = ◯ ◯ × ◯ = ◯
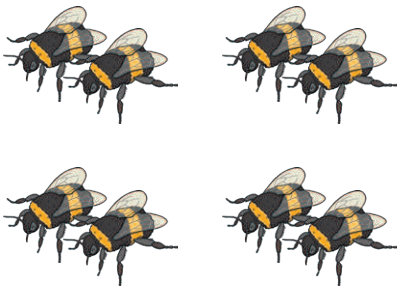	There are ◯ altogether. There are ◯ groups. There are ◯ in each group.	◯ ÷ ◯ = ◯ ◯ × ◯ = ◯
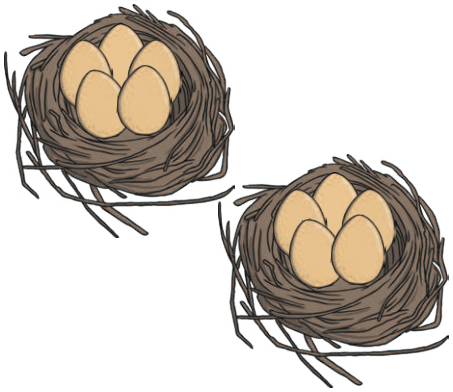	There are ◯ altogether. There are ◯ groups. There are ◯ in each group.	◯ ÷ ◯ = ◯ ◯ × ◯ = ◯
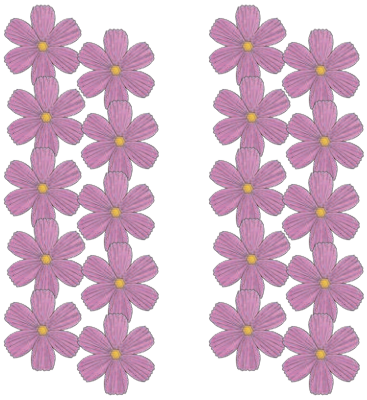	There are ◯ altogether. There are ◯ groups. There are ◯ in each group.	◯ ÷ ◯ = ◯ ◯ × ◯ = ◯

visit twinkl.com

Egg Tens and Ones

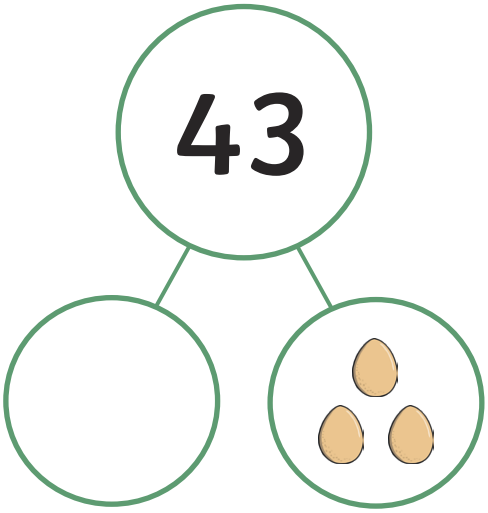

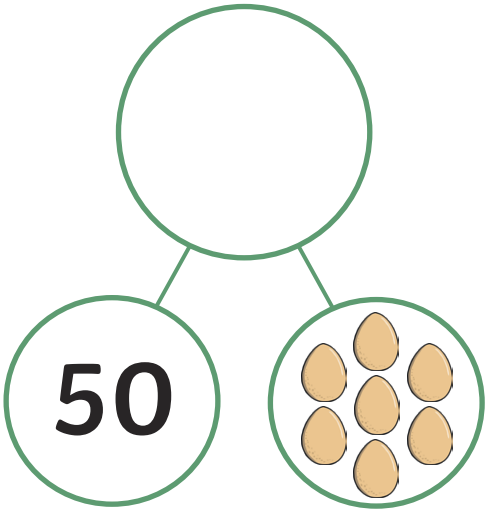

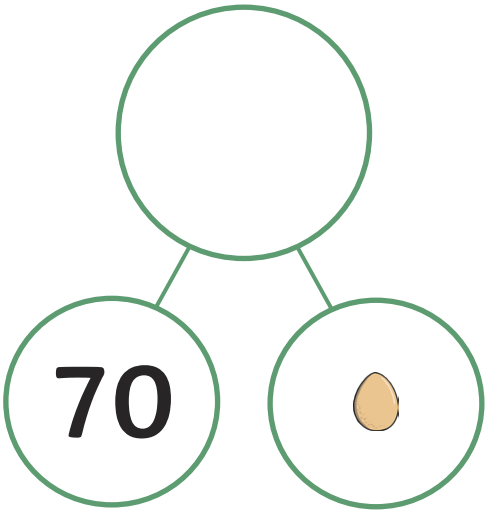

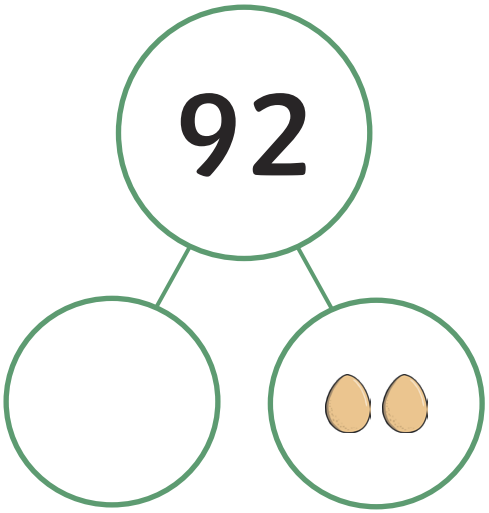

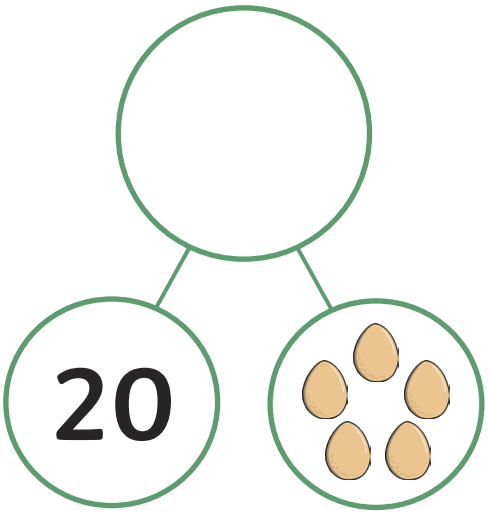

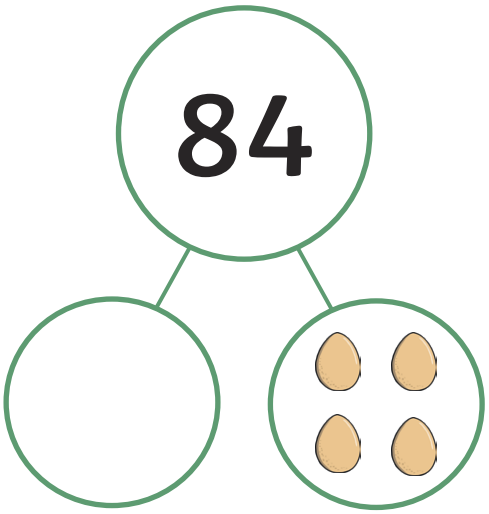

Complete the part-part-whole pictures by adding the missing number.

Spring Tally Chart

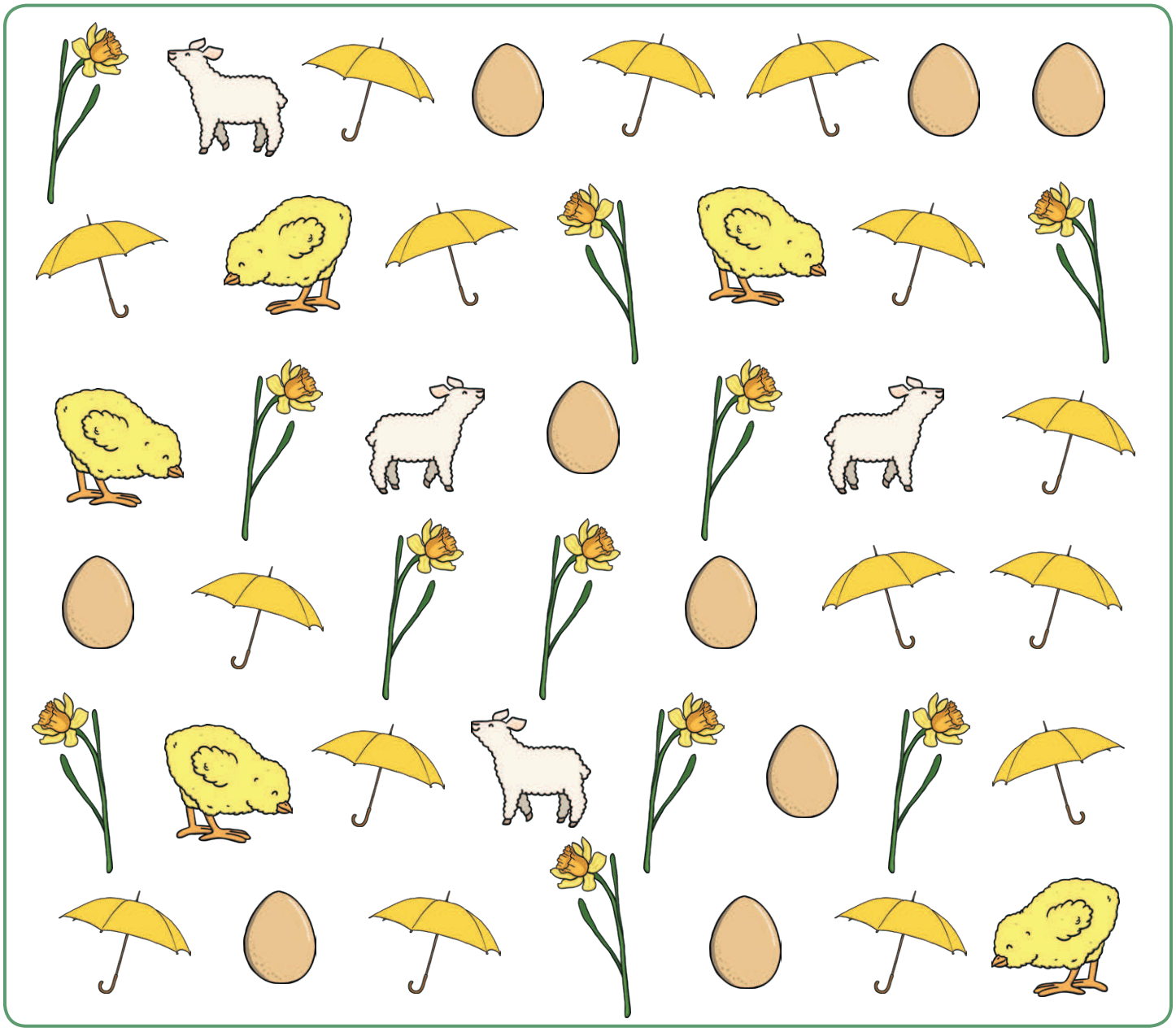

Count the objects to complete the tally chart.

Spring Picture	Tally	Total
Chick		
Egg		
Umbrella		
Lamb		
Daffodil		

visit twinkl.com

Chicken and Egg Pictogram

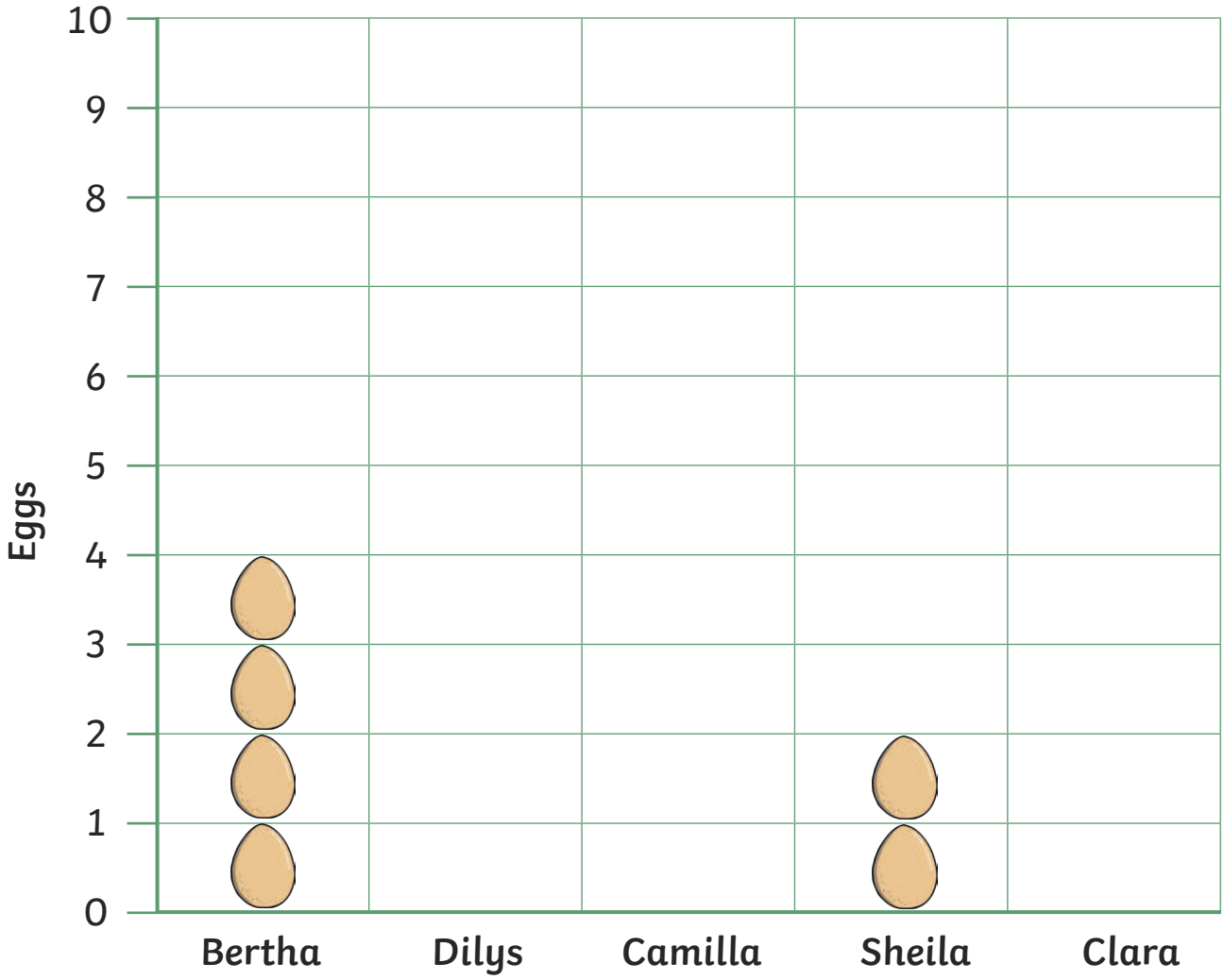

Connie has chickens in her garden. She recorded how many eggs they laid in a week. Complete the tally chart and pictogram using the data given.

Chicken's name	Tally
Bertha	
Dilys	𝍸 I
Camilla	𝍸 II
Sheila	
Clara	𝍸 III

Challenge: How many more eggs did Camilla lay than Bertha?

visit twinkl.com

Number Representations to 100

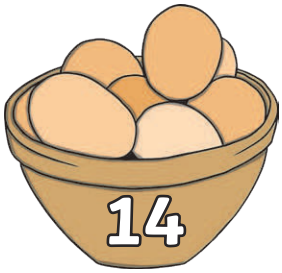

Draw circles in the ten-frames to represent the number on the egg baskets. Write the number in words. The first one has been done for you.

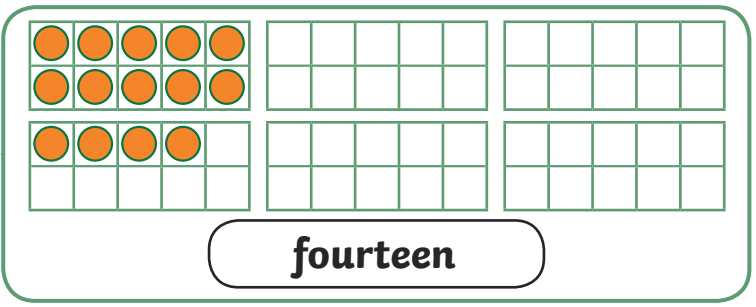

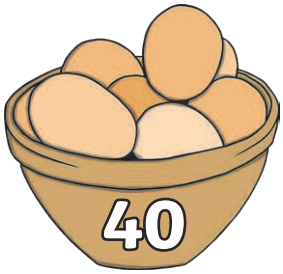

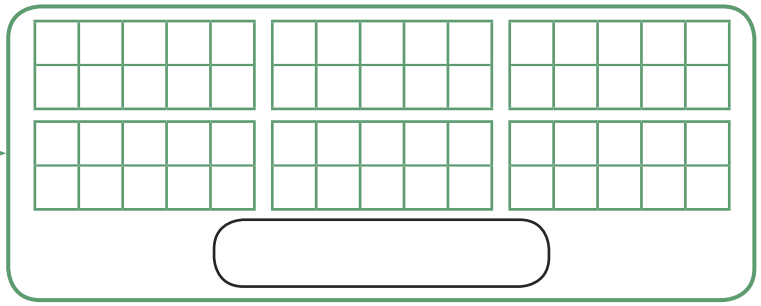

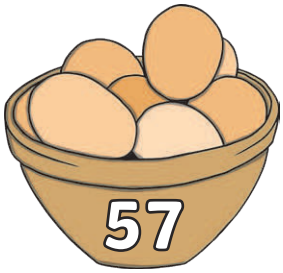

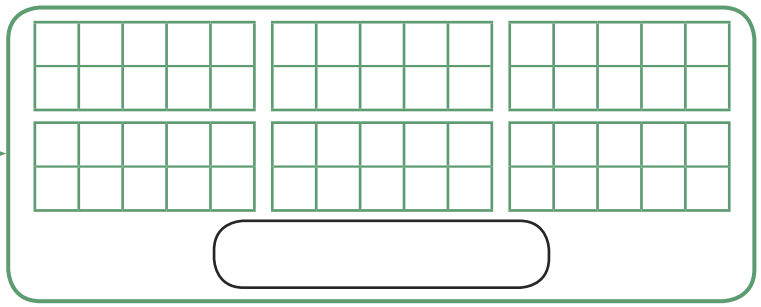

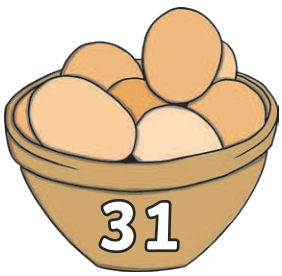

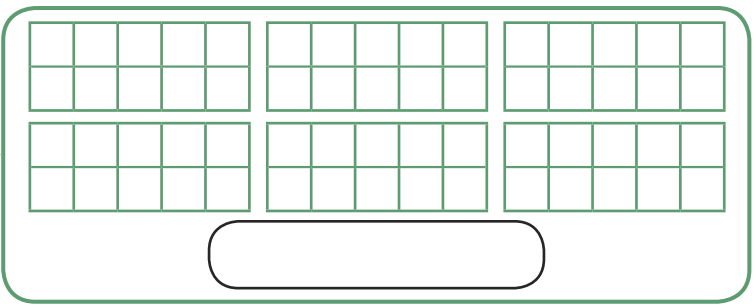

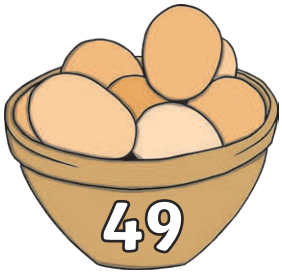

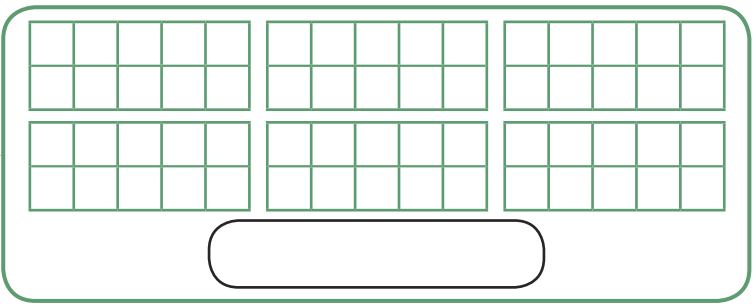

visit twinkl.com